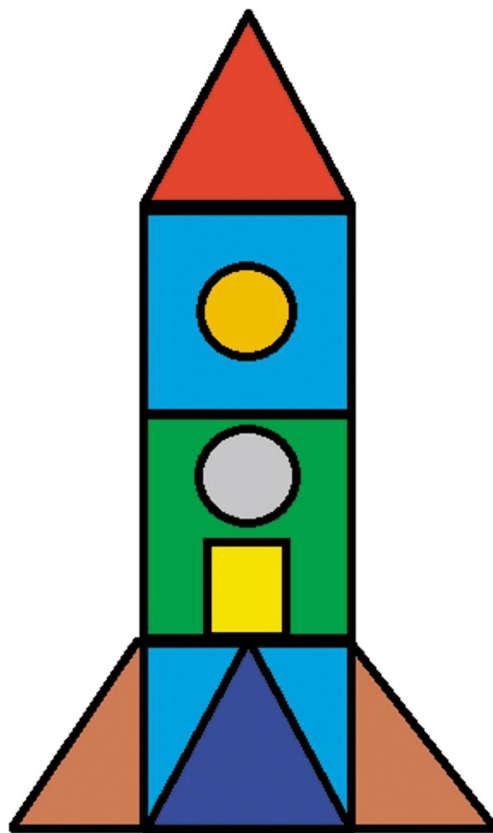
















„KOSMICZNA MATEMATYKA”



KARTY PRACY

1. Połącz obrazki z ich cieniami

















2. Ile elementów widzi kosmonauta?



Wersja 1: Policz elementy na obrazku i w kółku na dole strony wpisz odpowiednią liczbę.






Wersja 2: Narysuj w kółku tyle kreseczek ile jest obrazków











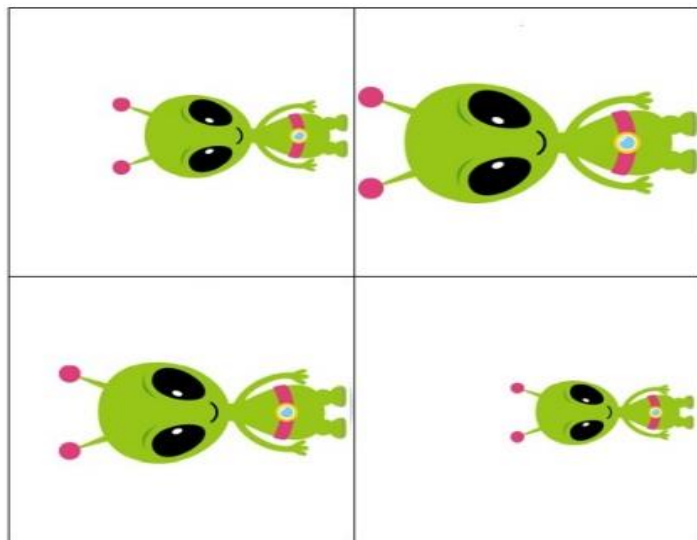




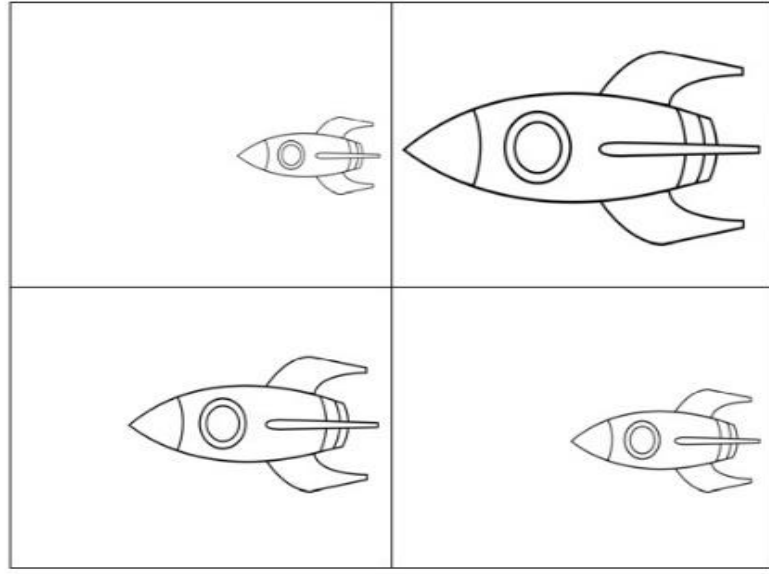


3.

Wytnij, a następnie ułóż i przyklej obrazki od największego do najmniejszego.

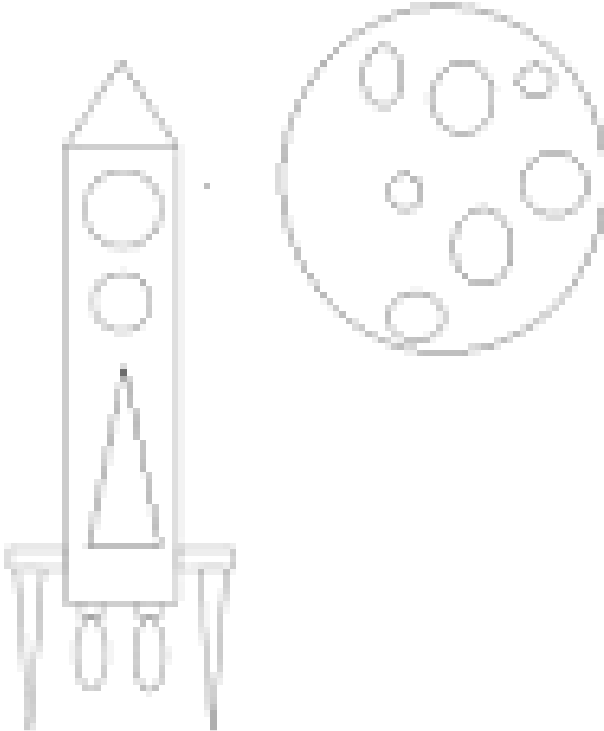






Wytnij, a następnie ułóż obrazki od największego do najmniejszego.



4.

POLICZ FIGURY GEOMETRYCZNE



	_____		_____
	_____		_____

przedskolankowo.pl

Opracowano na podstawie:

www.przedskolankowo.pl i www.eduzabawy.pl